# Week 10, Day 3

# Use counting up to find change and differences between prices

**Each day covers one maths topic. It should take you about 1 hour or just a little more.**

1.

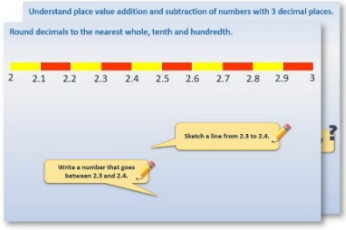

Start by carefully reading through the **Learning Reminders**.

---

2.

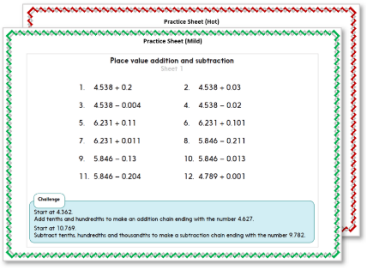

Tackle the questions on the **Practice Sheet**.
   There might be a choice of either Mild (easier) or Hot (harder)!
   Check the answers.

---

3.

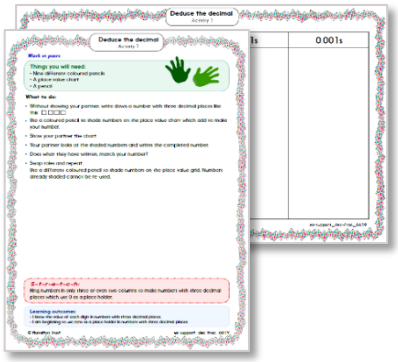

Finding it tricky? That's OK… have a go with a grown-up at **A Bit Stuck?**

---

4.

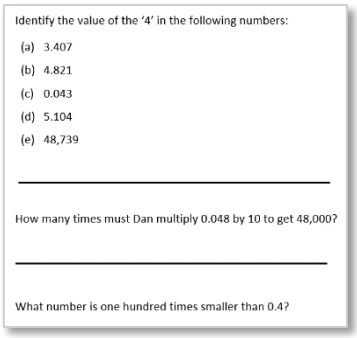

Have I mastered the topic? A few questions to **Check your understanding**.
   Fold the page to hide the answers!

© Hamilton Trust

# Learning Reminders

## Use counting up to find change and differences between prices.

Let's pretend that you have a £100 budget for a bedroom makeover.

| | |
|---|---|
| bean bag £14.79 | lava lamp £18.49 |
| duvet cover £24.45 | rug £35.25 |
| bookshelves £45.78 | computer chair £32.45 |
| computer desk £58.38 | hanging chair £45.79 |

Let's choose two items, the bean bag and duvet cover.
We want to find how much change is left from our £100 budget.

We can use a bar model to show what we have spent and what we need to find.

| £100 | | |
|---|---|---|
| Bean bag £14.79 | Duvet £24.45 | Change? |

© Hamilton Trust

# Learning Reminders

## Use counting up to find change and differences between prices

This is a **2-step problem.**

**First use column addition** to find the total coat of the bean bag and duvet.

| | |
|---|---|
| | £14.79 |
| + | £24.45 |
| | 1 1 |
| | £39.24 |

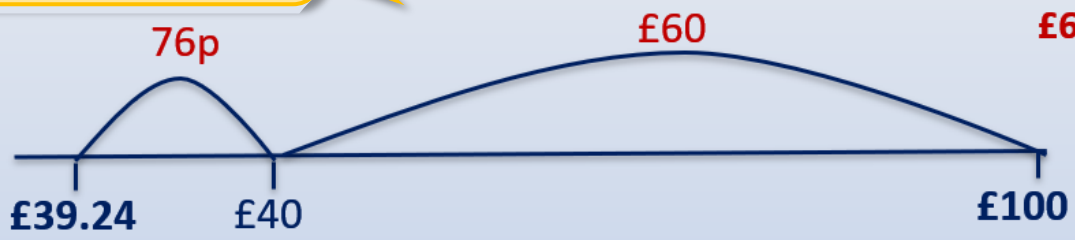

Then, **count up** using a number line jotting to find the change from £100.

**£60.76 left!**

Choose two more items from the list. Find the total cost, then calculate the change from £100.

© Hamilton Trust

# Practice Sheet Mild

## Finding change

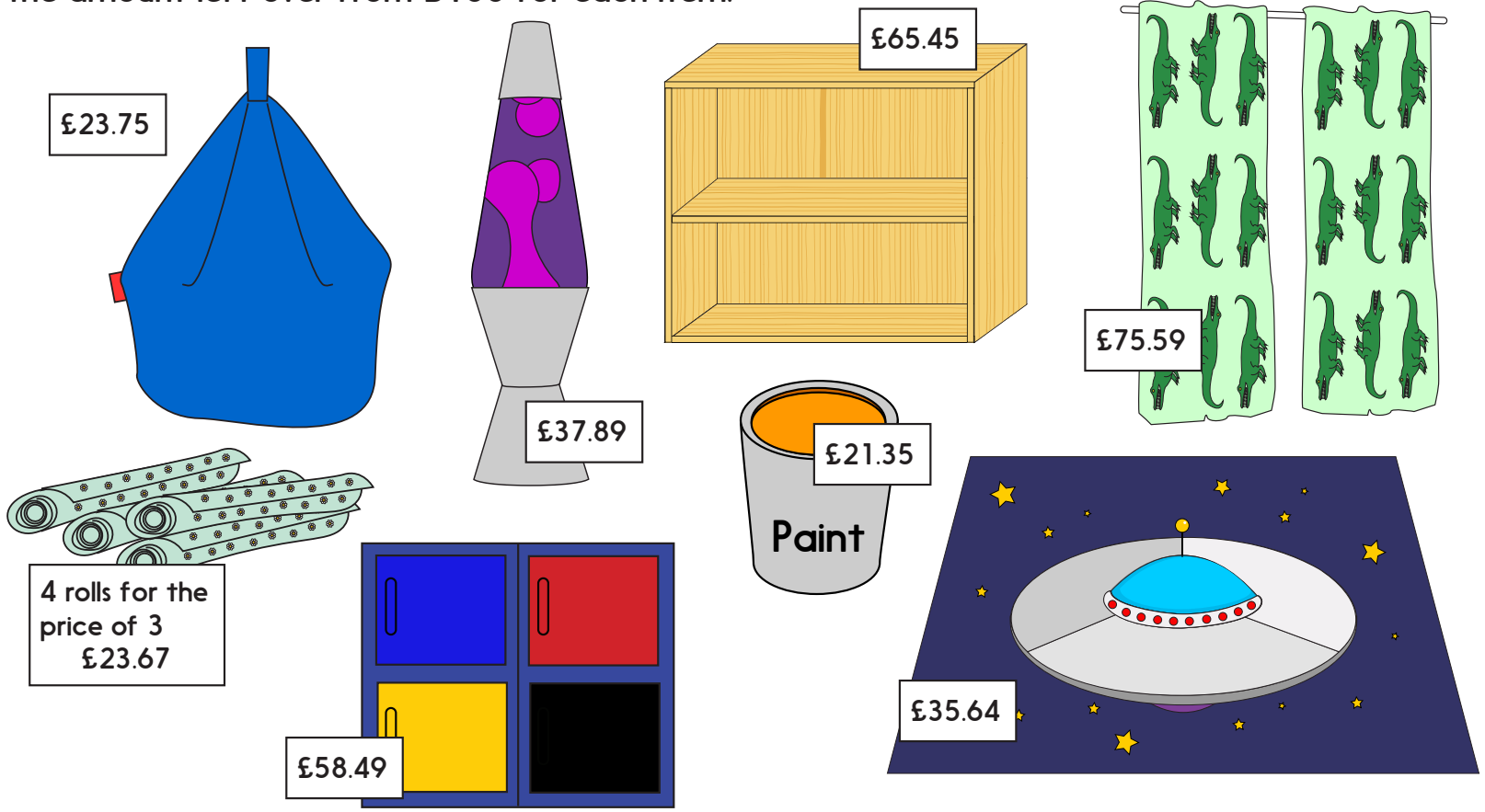

Find the amount left over from £100 for each item.

Choose two of your answers to check with addition.

**Challenge**

Choose two items with a total cost of less than £100. How much would be left over from £100?

© Hamilton Trust

# Practice Sheet Hot

## Price differences

Find the difference in online and in-store price for each item:

| | Online | In store | |
|---|---|---|---|
| Item | Price | Price | Difference |
| Beanbag 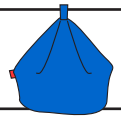 | £23.75 | £19.89 | |
| Lava lamp 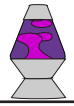 | £37.89 | £36.56 | |
| Curtains 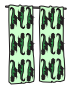 | £75.59 | £79.50 | |
| Wallpaper 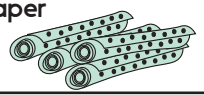 | £23.67 | £29.96 | |
| Rug 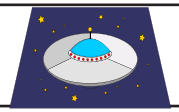 | £35.64 | £32.78 | |
| Paint 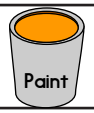  | £21.35 | £23.15 | |
| Bookcase 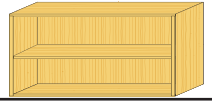 | £65.45 | £59.69 | |
| Cupboard 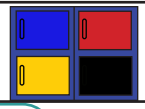 | £58.49 | £62.20 | |

**Challenge**

Choose two items with a total cost of less than £100. How much would be left over from £100?
Repeat for another pair.

© Hamilton Trust

# Practice Sheets Answers

## Finding change (mild)

| | |
|---|---|
| Beanbag | £100 - £23.75 = £76.25 |
| Lava lamp | £100 - £37.89 = £62.11 |
| Bookcase | £100 - £65.45 = £34.55 |
| Curtains | £100 - £75.59 = £24.41 |
| Wallpaper | £100 - £23.67 = £76.33 |
| Storage cabinet | £100 - £58.49 = £41.51 |
| Paint | £100 - £21.35 = £78.65 |
| Rug | £100 - £35.64 = £64.36 |

**Challenge**

Choose two items with a total cost of less than £100. How much would be left over from £100?

e.g. Orange paint £21.35 + lava lamp £37.89 = £59.24
£100 - £59.24 = £40.76
e.g. Space rug £35.64 + storage box £58.49 = £94.13
£100 - £94.13 = £5.87

## Price differences (hot)

| | Online | In store | |
|---|---|---|---|
| Item | Price | Price | Difference |
| Beanbag | £23.75 | £19.89 | £3.86 |
| Lava lamp | £37.89 | £36.56 | £1.33 |
| Curtains | £75.59 | £79.50 | £3.91 |
| Wallpaper | £23.67 | £29.96 | £6.29 |
| Rug | £35.64 | £32.78 | £2.86 |
| Paint | £21.35 | £23.15 | £1.80 |
| Bookcase | £65.45 | £59.69 | £5.76 |
| Cupboard | £58.49 | £62.20 | £3.71 |

**Challenge**

Choose two items with a total cost of less than £100. How much would be left over from £100?

e.g. Orange paint £21.35 + lava lamp £37.89 = £59.24
£100 - £59.24 = £40.76
e.g. Space rug £35.64 + storage box £58.49 = £94.13
£100 - £94.13 = £5.87

© Hamilton Trust

# A Bit Stuck?
## Winter warmers

***Work in pairs***

**Things you will need:**
- A pencil

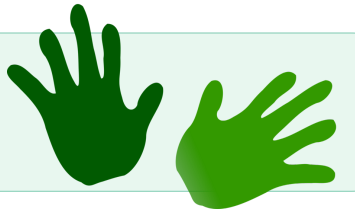

**What to do:**

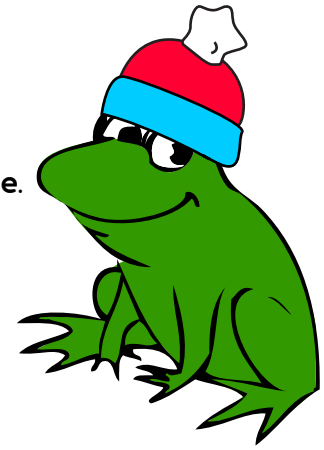

- Take it in turns to choose a hat or a beanie from the web page.
- Use Frog to find the change from £5.
- How many hats can you buy before you run out of time?

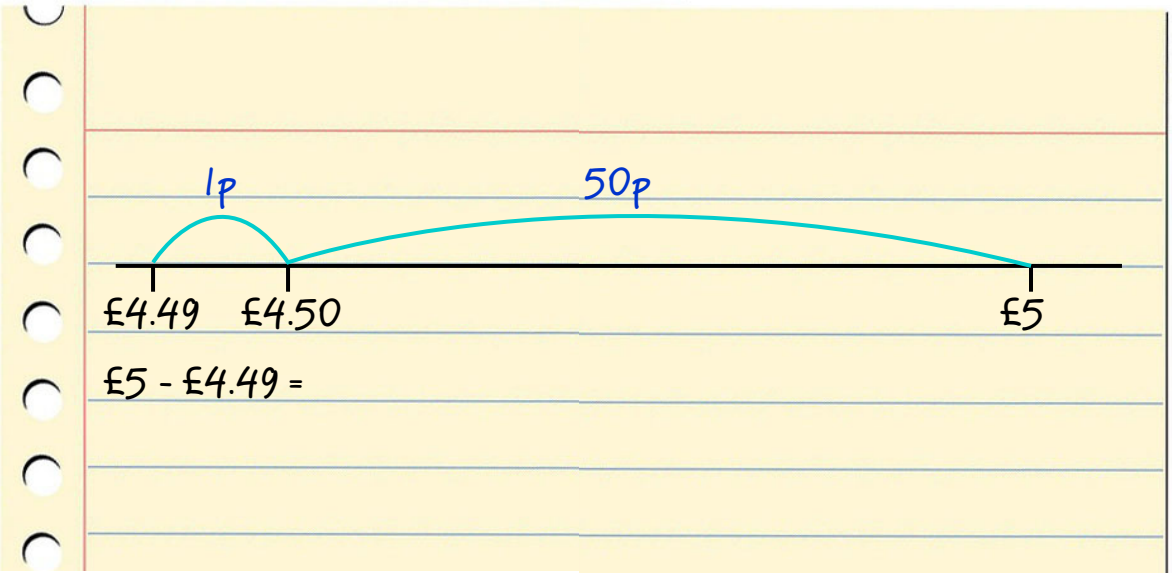


***S-t-r-e-t-c-h:***
Choose two hats and find the change from £10.

**Learning outcomes:**
- I can use Frog to find the change from £5 (answers less than £1).
- I am beginning to use Frog to find the change from £10.

© Hamilton Trust

# Hamilton Education go outdoors

Search GO

Your account Your basket

Men's | Women's | Kid's | Walking | Running | Climbing | Camping

## Winter hats

Wrap up and keep warm this winter with our latest range of winter hats.

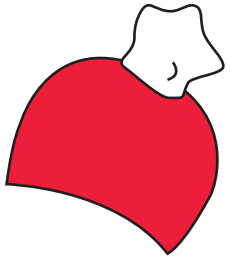

Red pom-pom beanie
**£4.49**

Add to basket

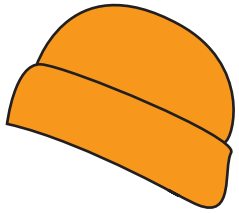

Orange plain knit beanie
**£4.85**

Add to basket

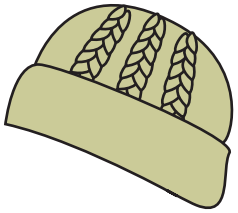

Khkai Aran knit beanie
**£4.63**

Add to basket

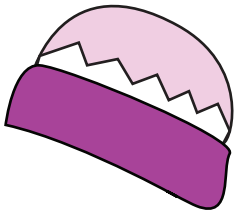

Purple zig-zag striped beanie
**£4.75**

Add to basket

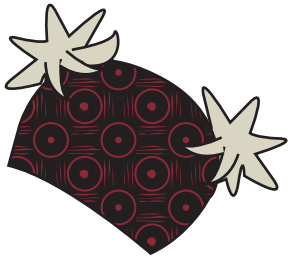

Techno pattern double pom-pom beanie
**£4.25**

Add to basket

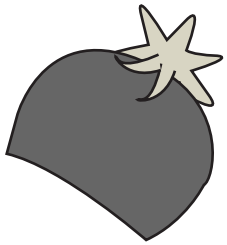

Grey pom-pom beanie
**£4.37**

Add to basket

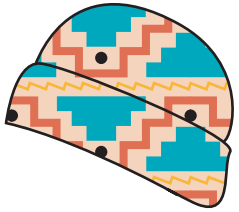

Aztec knit beanie
**£4.59**

Add to basket

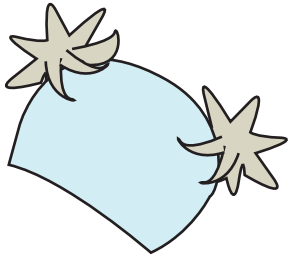

Pale blue fluffy pom-pom beanie
**£4.46**

Add to basket

© Hamilton Trust

# Check your understanding

***Questions***

Choose two numbers, then find the difference between them.

| | | | |
|---|---|---|---|
| 16.12 | 13.57 | 8.87 | 14.45 |

Repeat this twice.

Calculate the missing numbers:

(a) 23.4 – ☐ = 18.67

(b) 15.5 = ☐ + 8.78

(c) 32.4 – 18.55 = ☐

Calculate the change from £100 when buying:

- chair £56.89
- table £75.37
- rug £20.08

© Hamilton Trust

# Check your understanding

***Answers***

Choose two numbers and find the difference between them.

Any 2 from:

16.12 - 14.45 = 1.67 16.12 - 13.57 = 2.55

16.12 - 8.87 = 7.25 14.45 - 13.57 = 0.88

14.45 - 8.87 = 5.58 13.57 - 8.87 = 4.7

---

Write the missing numbers.

(a) 23.4 - [4.73] = 18.67

(b) 15.5 = [6.72] + 8.78

(c) 32.4 - 18.55 = [13.85]

---

Find change from £100 when buying:

- chair £56.89 £43.11
- table £75.37 £24.63
- rug £20.08 £79.92

These are probably best answered by **counting up** to find the difference.

© Hamilton Trust